The materials for building construction

Activities

EXERCISE1.

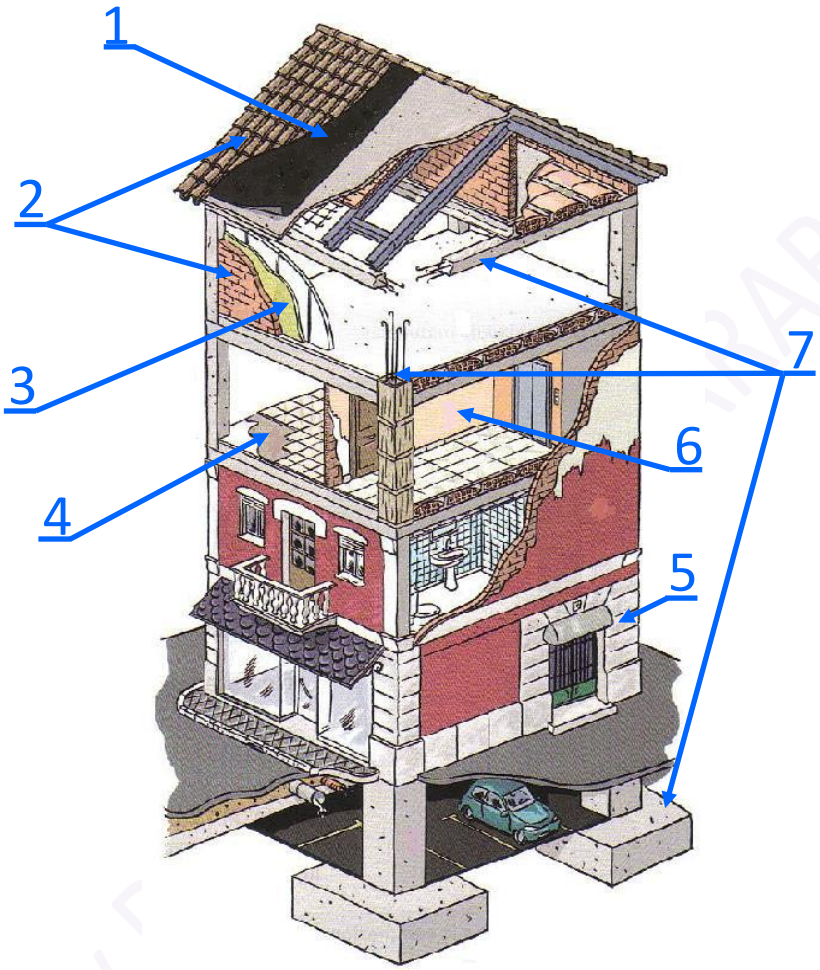

Write the name of the elements numbered below and how are made:

1	
2	
3	
4	
5	
6	
7	

Technology Department IES ARABULEILA

EXERCISE 2. Answer the following question:

Which material are the elements bellow made of? Write the answer on the right column

Beam	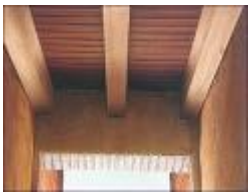	
Bathroom wall	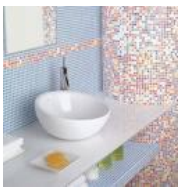	
Alhambra columns	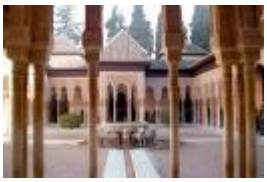	
Roof	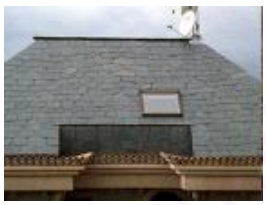	
Aqueduct of Segovia	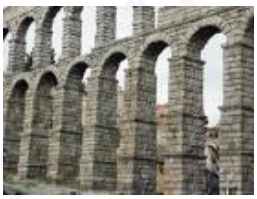	

Technology Department IES ARABULEILA

EXERCISE 3. Write the names of the materials which the following objects are made of:

OBJECT	
1 Floor of a room	
2 Pillars/columns	
4 Foundations	
5 Ceiling of a room	
6 Insulating material	
7 Room partitions	
8 Roof tiles	

Technology Deparment IES ARABULEILA